Math Frogs

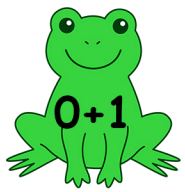

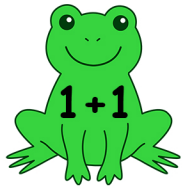

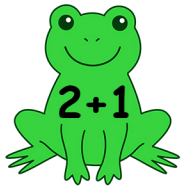

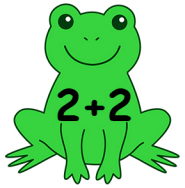

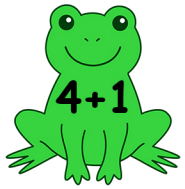

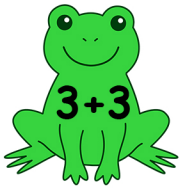

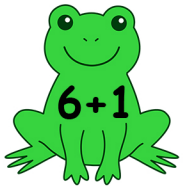

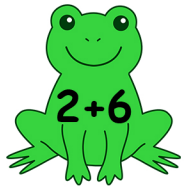

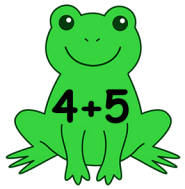

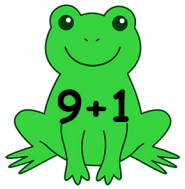

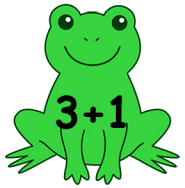

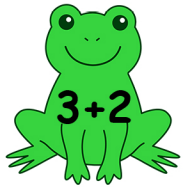

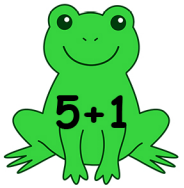

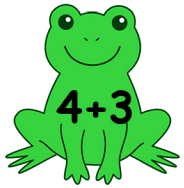

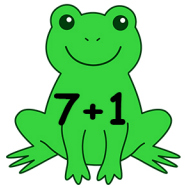

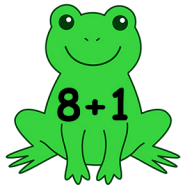

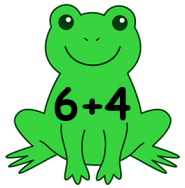

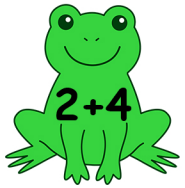

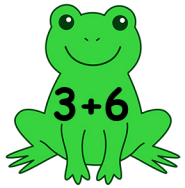

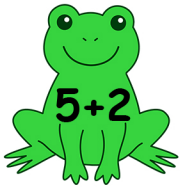

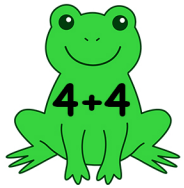

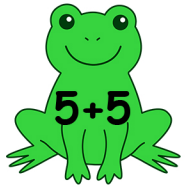

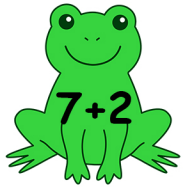

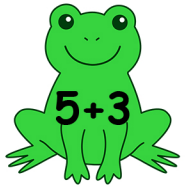

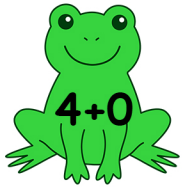

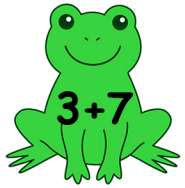

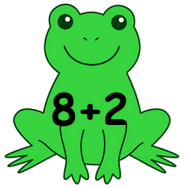

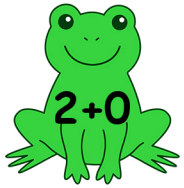

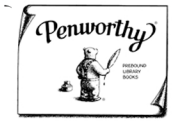

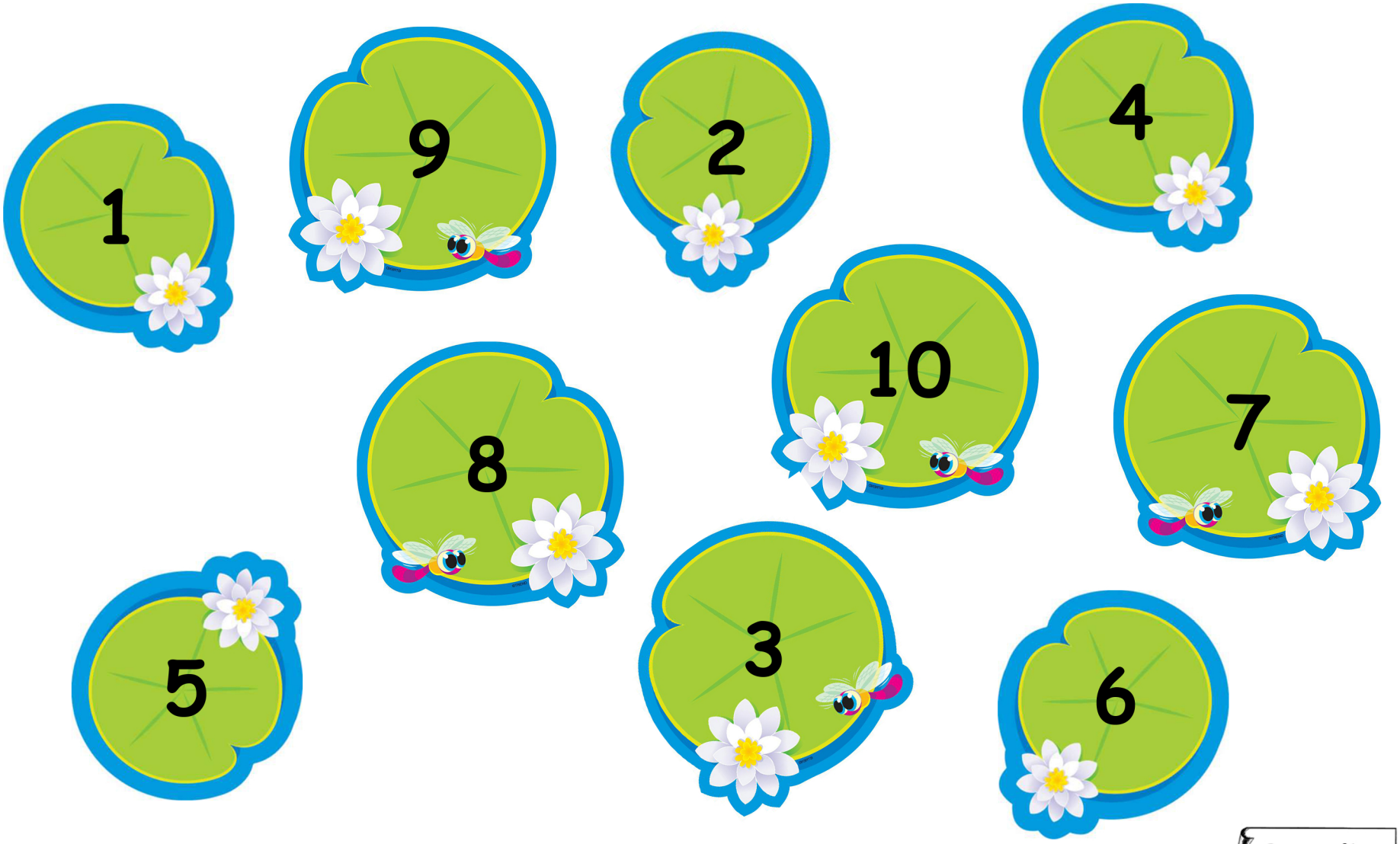

Can you find the right lily pad for each frog?Cut apart the frogs and match their equations to the totals on the lily pads!

Penworthy
REBOUND LIBRARY BOOKS